Area of a Quadrilateral

Find the area of each quadrilateral.

1)

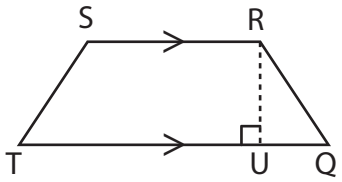

2)

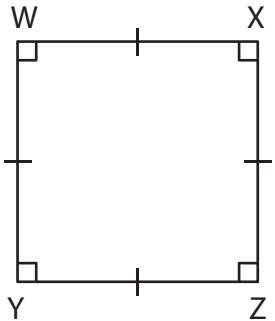

3)

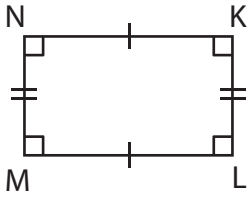

T
R
Ar

3 yd

4)

Q

W

1 ft

Ar

Preview

Become a member to unlock unrestricted access to both printable and online worksheets.

www.tutoringhour.com

7)

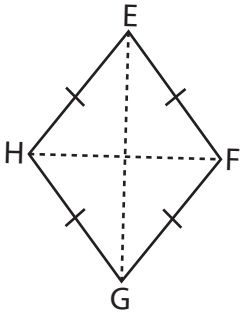

HF = 9.5 ft, EG = 13.2 ft

Area = _____

8)

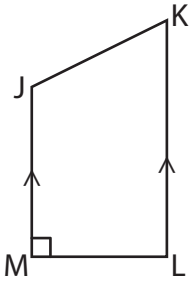

JM = 5.4 yd, KL = 7.7 yd, ML = 2.2 yd

Area = _____

9)

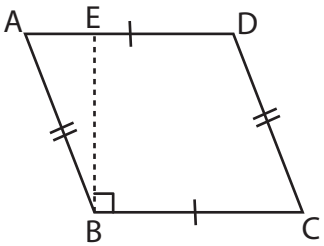

BC = 6.4 in, EB = 4.6 in

Area = _____