Area of a Parallelogram

Find the area of each parallelogram.

1)

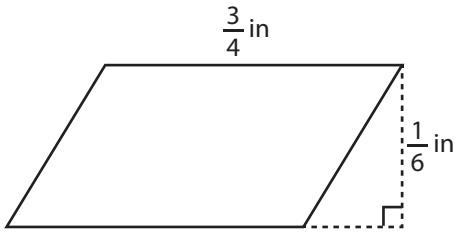

2)

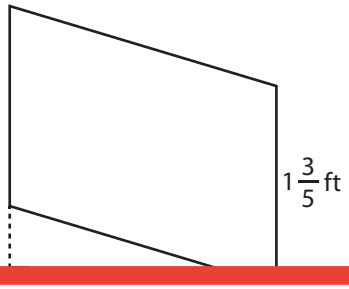

3)

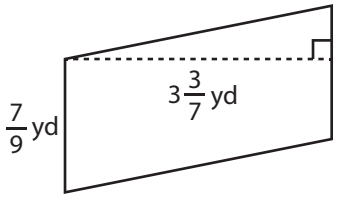

Ar

4)

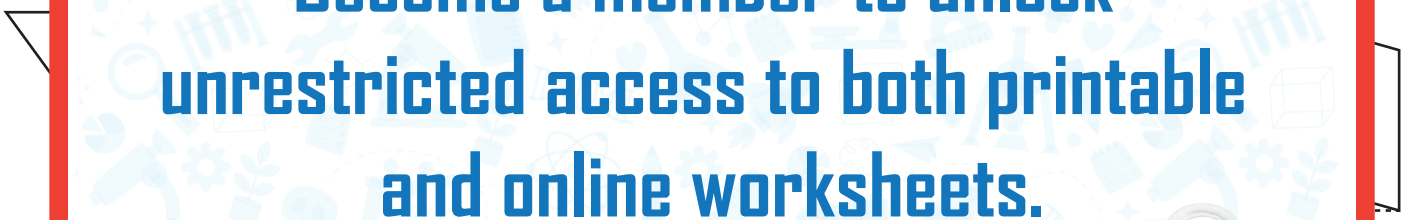

Ar

Preview

Become a member to unlock unrestricted access to both printable and online worksheets.

www.tutoringhour.com

7)

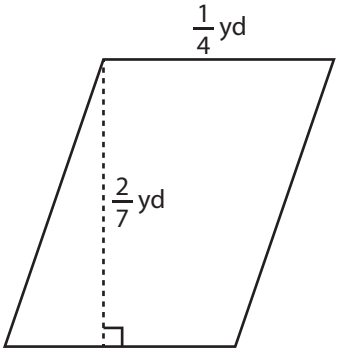

8)

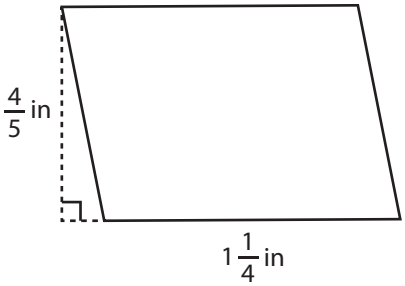

9)

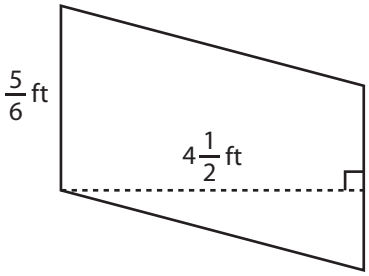

Area = _____

Area = _____

Area = _____