Area of an Annulus

Find the area of the shaded region in each figure. Express your answer in terms of π.

1)

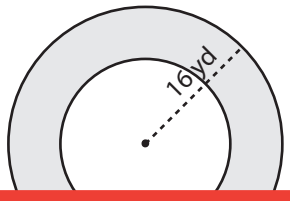

2)

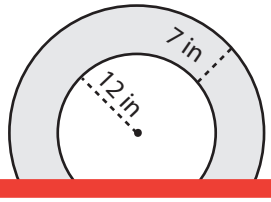

3)

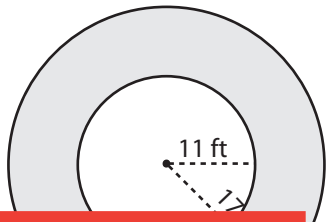

Preview

Become a member to unlock unrestricted access to both printable and online worksheets.

www.tutoringhour.com

4)

7)

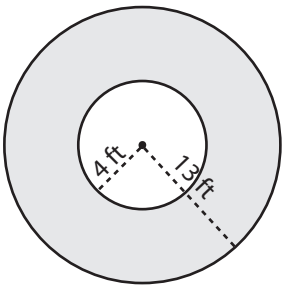

8)

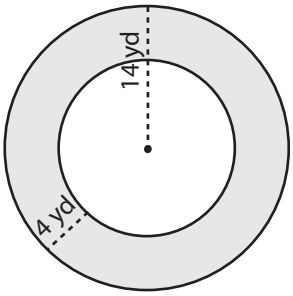

9)

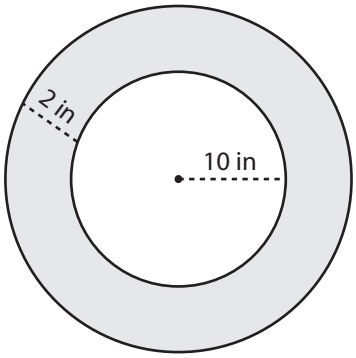