# Area of an Annulus

Find the area of the shaded region in each figure. Round your answer to two decimal places. (Use 3.14 for π.)

1)

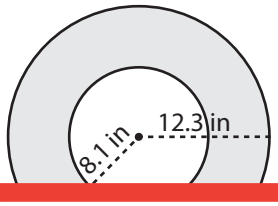


2)

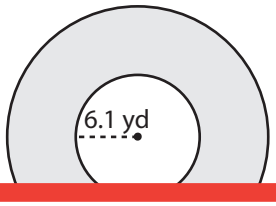


3)

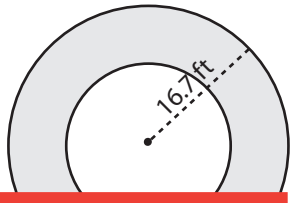


Preview

Become a member to unlock unrestricted access to both printable and online worksheets.

www.tutoringhour.com

4)

7)

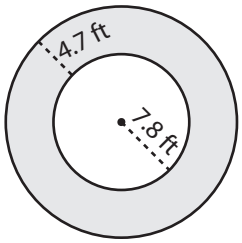


8)

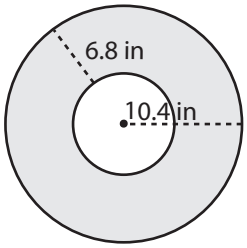


9)

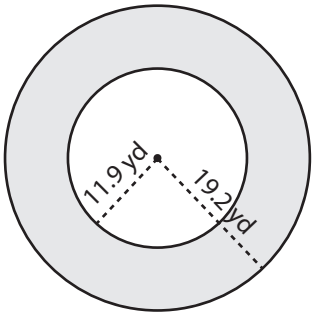