Types of Angles

Identify the angles formed by the sides of the shapes as acute, obtuse, or right.

1)

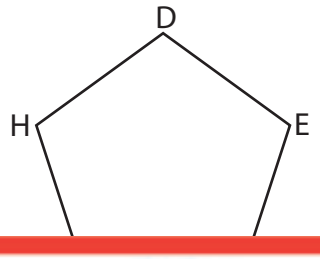

2)

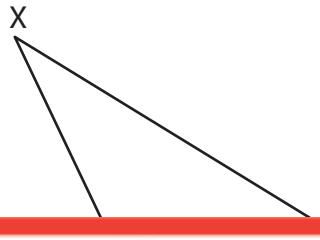

ngle.

3)

Preview

Become a member to unlock unrestricted access to both printable and online worksheets.

www.tutoringhour.com

ngle.

5)

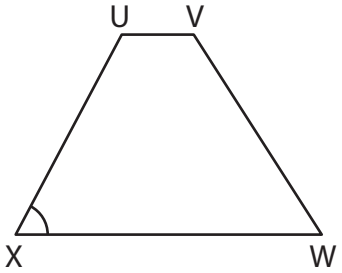

∠UXW is an _____ angle.

6)

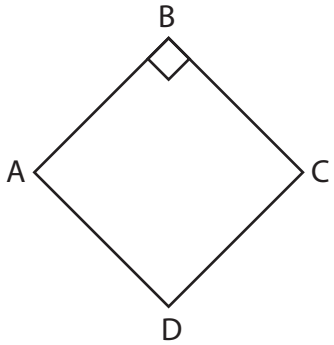

∠ABC is an _____ angle.