Classifying Angles

Identify each angle as acute, right, obtuse, straight, or reflex.

1)

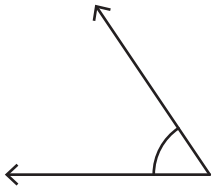

2)

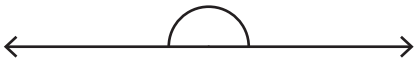

3)

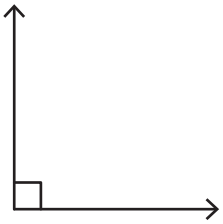

4)

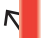

7)

Preview

Become a member to unlock unrestricted access to both printable and online worksheets.

www.tutoringhour.com

10) 225^0

11) 47^0

12) 108^0