# Classifying Angles

Identify each angle as acute, right, obtuse, straight, or reflex.

1)

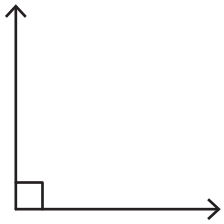

2)

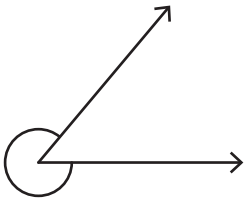

3)

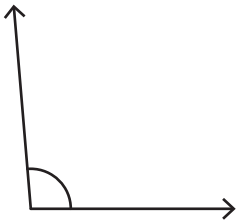

4)

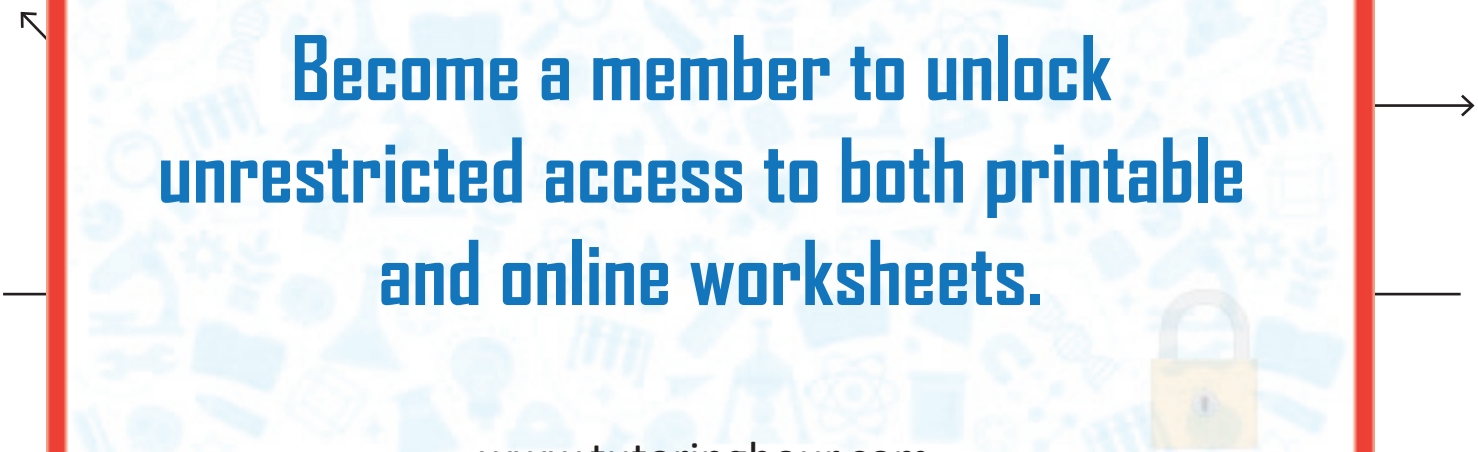

7)

Preview

Become a member to unlock unrestricted access to both printable and online worksheets.

www.tutoringhour.com

10) $180^0$

11) $173^0$

12) $61^0$