Complementary Angles

1) Find the pair of angles that are complementary.

a) $52^0, 38^0$ b) $57^0, 44^0$ c) $28^0, 54^0$ d) $74^0, 30^0$

2) Which pair of angles is not complementary?

a)

3) W

a)

4) W

Preview

Become a member to unlock unrestricted access to both printable and online worksheets.

www.tutoringhour.com

a) 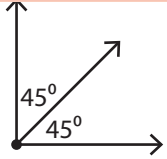

b) 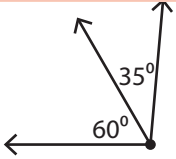

c) 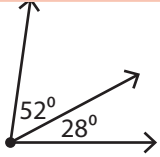

5) Find the pair of angles that are not complementary.

a) $56^0, 34^0$ b) $71^0, 19^0$ c) $12^0, 78^0$ d) $22^0, 58^0$