Reading a Protractor

Read each protractor and match it to the correct angle measure.

1)

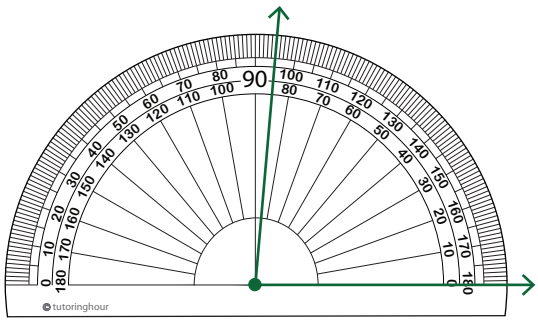

70^0

2)

3)

4)

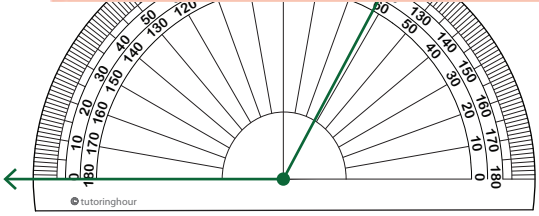

123^0

5)

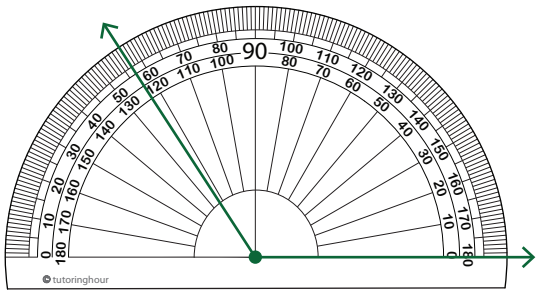

54^0

Preview

Become a member to unlock unrestricted access to both printable and online worksheets.

www.tutoringhour.com