Estimating Angles

Choose the estimation of the measure of each angle.

1) 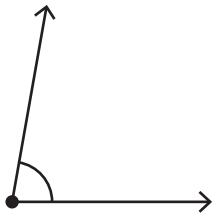

a) 80^0 approx. b) 50^0 approx. c) 25^0 approx.

2) 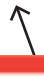

ox.

3) ox.

4) ox.

Preview

Become a member to unlock unrestricted access to both printable and online worksheets.

www.tutoringhour.com

5) 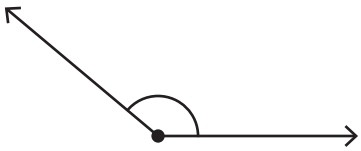

a) 175^0 approx. b) 140^0 approx. c) 110^0 approx.

6) 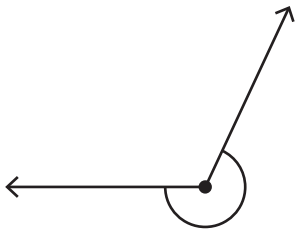

a) 285^0 approx. b) 200^0 approx. c) 245^0 approx.