Number Line Addition | 0 - 5

Indicate hops on each number line and complete the addition sentences.

1)

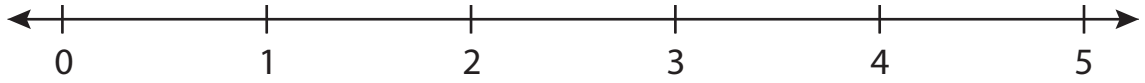

3 + 1 = _____

2) 2 + 3 = _____

Preview

Become a member to unlock unrestricted access to both printable and online worksheets.

www.tutoringhour.com

3)

4)

5)

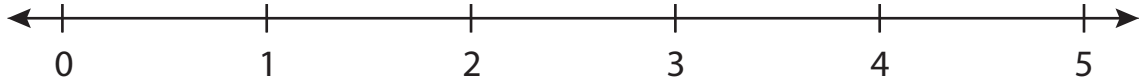

1 + 3 = _____

6)

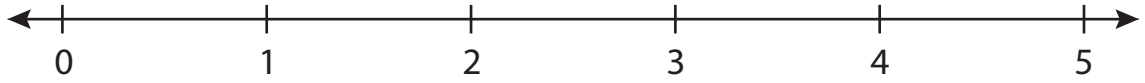

0 + 2 = _____