Number Line Addition | 0 - 5

Indicate hops on each number line and complete the addition sentences.

1)

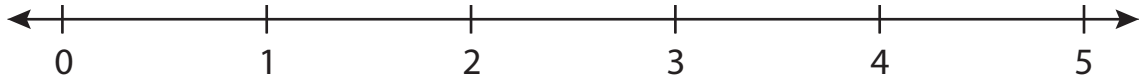

4 + 1 = _____

2) 0 + 5 = _____

Preview

Become a member to unlock unrestricted access to both printable and online worksheets.

www.tutoringhour.com

3)

4)

5)

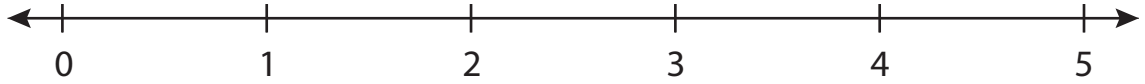

2 + 2 = _____

6)

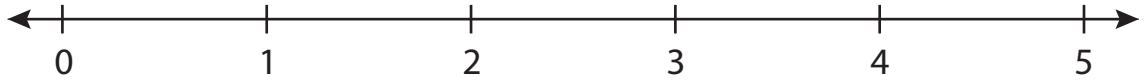

2 + 3 = _____