Making Ten

Draw additional counters to make 10. Write the number of counters added and complete the addition equation.

1)

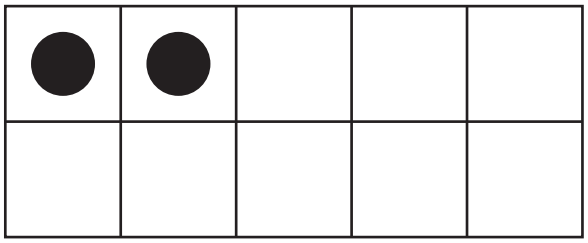

2 + ☐ = 10

2)

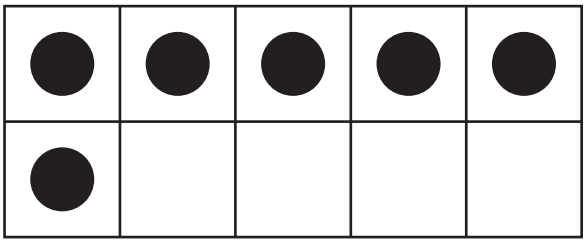

6 + ☐ = 10

3)

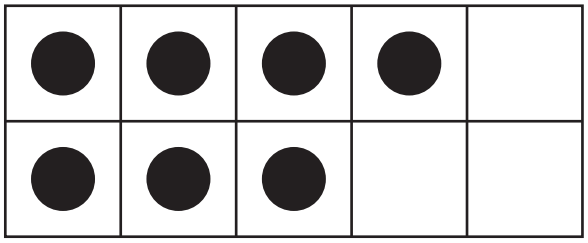

7 + ☐ = 10

4)

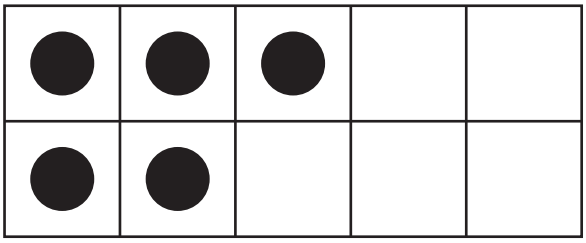

5 + ☐ = 10

5)

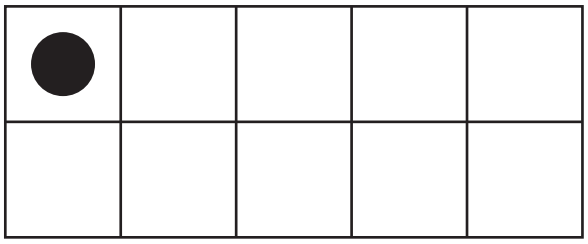

1 + ☐ = 10

6)

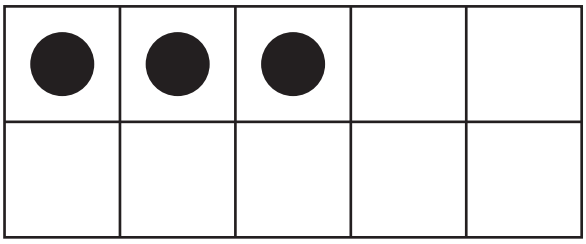

3 + ☐ = 10

7)

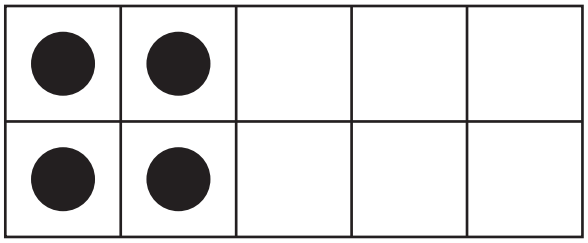

4 + ☐ = 10

8)

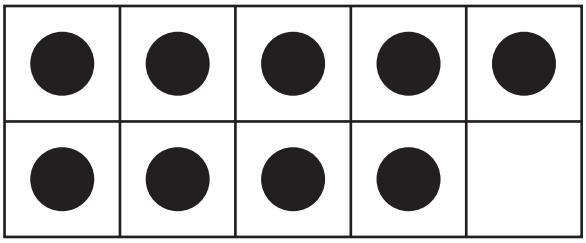

9 + ☐ = 10