Making Ten

Answer Key

Draw additional counters to make 10. Write the number of counters added and complete the addition equation.

1)

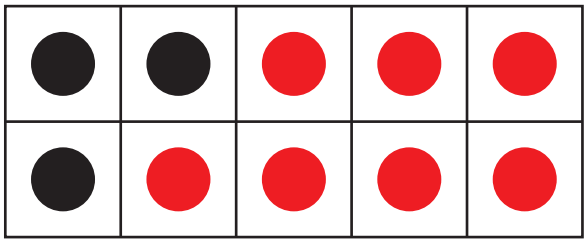

3 + 7 = 10

2)

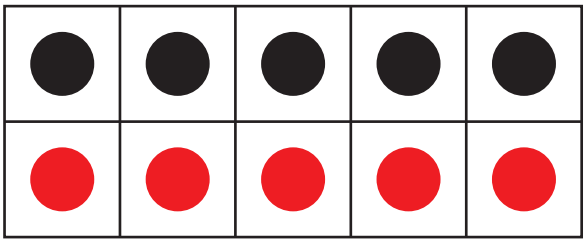

5 + 5 = 10

3)

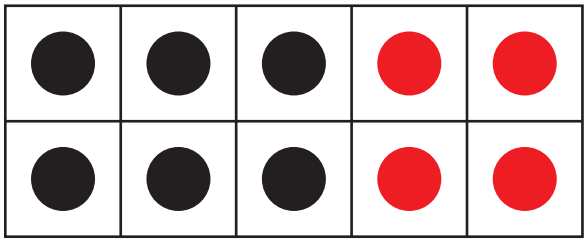

6 + 4 = 10

4)

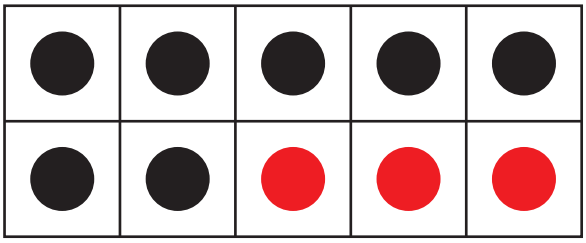

7 + 3 = 10

5)

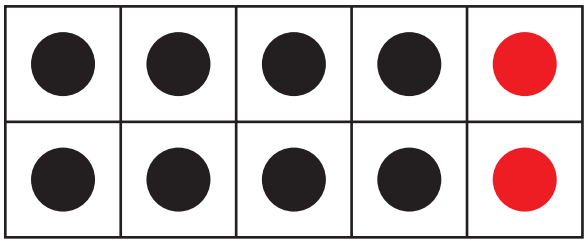

8 + 2 = 10

6)

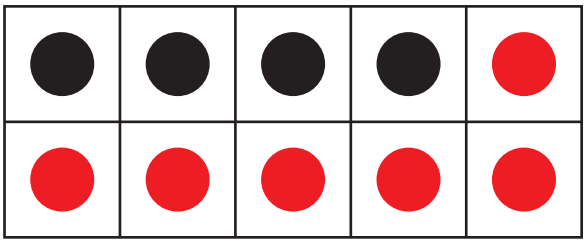

4 + 6 = 10

7)

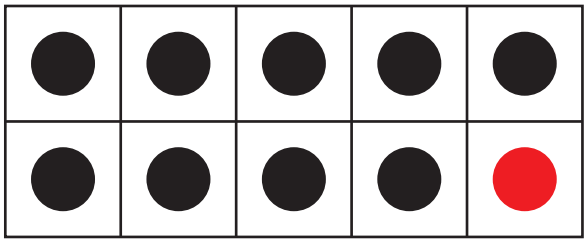

9 + 1 = 10

8)

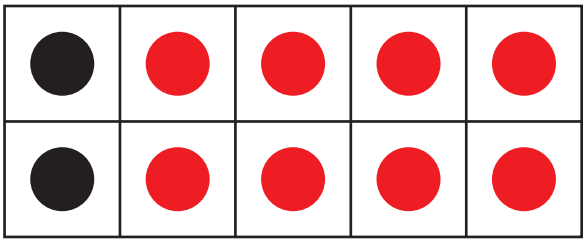

2 + 8 = 10