Roll, Slide, and Stack

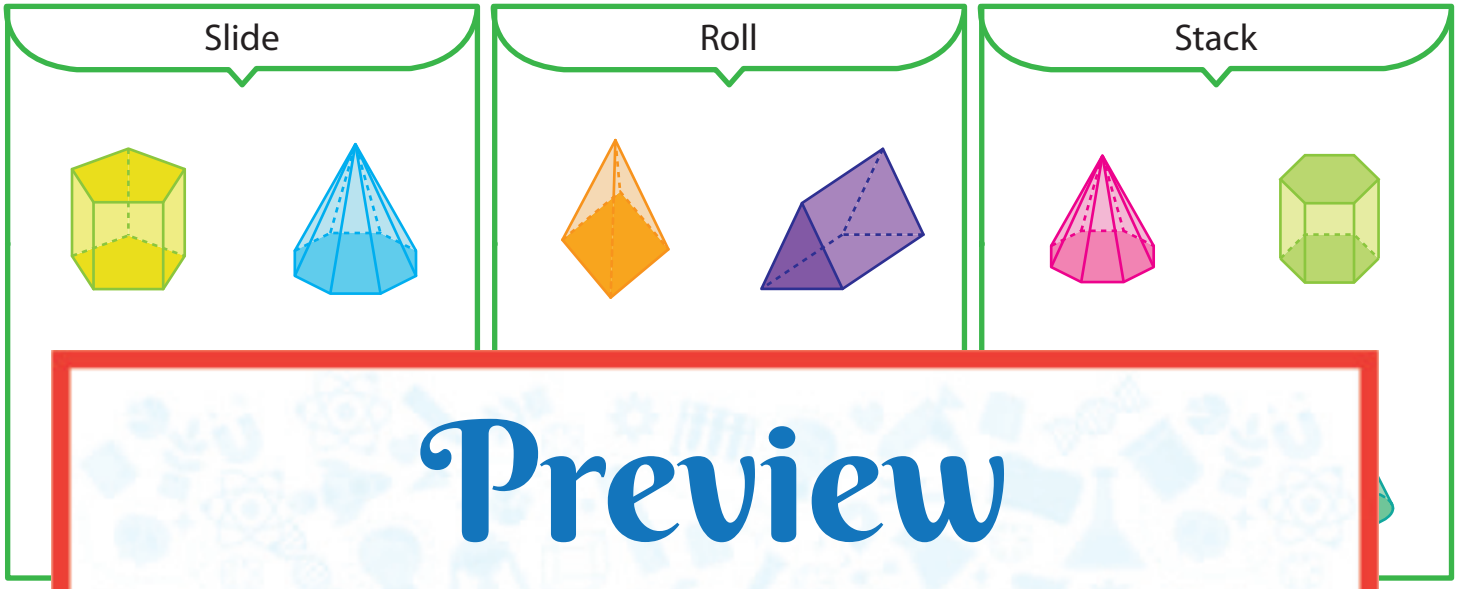

A) Identify the shapes that can roll, slide, or stack and circle appropriately.

Preview

Become a member to unlock unrestricted access to both printable and online worksheets.

www.tutoringhour.com

B)

1

ll

ck

C)

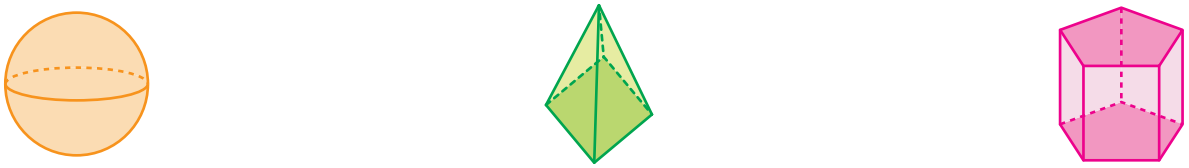

a) Which of these shapes can slide? _____

b) Which of these shapes can slide and stack? _____

c) Which of these shapes can roll? _____