Faces, Edges, and Vertices

Name the 3D shape that resembles each real-life object, and write the number of faces, edges, and vertices it has.

1

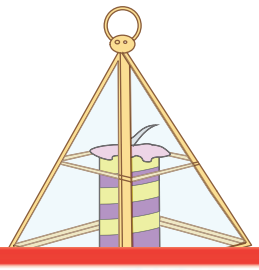

Name: _____

Faces	Edges	Vertices

2

3

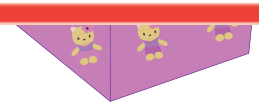

Preview

Become a member to unlock unrestricted access to both printable and online worksheets.

www.tutoringhour.com

4

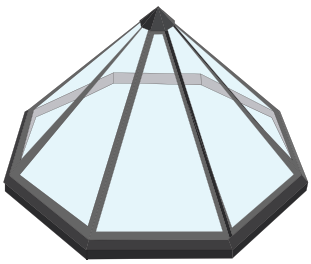

Name: _____

Faces	Edges	Vertices