Surface Area of a Sphere

Find the surface area of each sphere. (Use 3.14 for π.)

1)

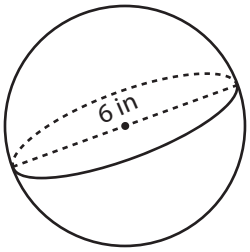

2)

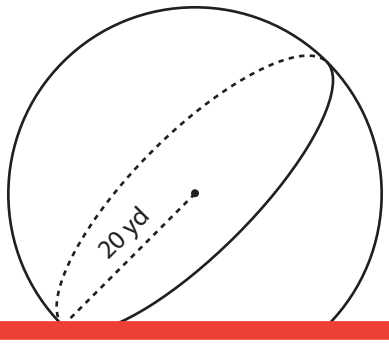

3)

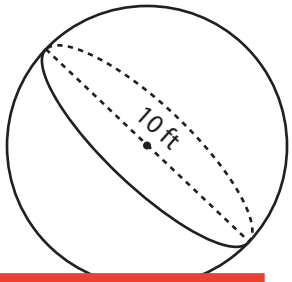

4)

Preview

Become a member to unlock unrestricted access to both printable and online worksheets.

www.tutoringhour.com

7)

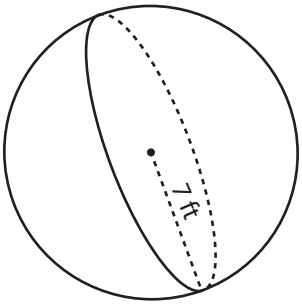

8)

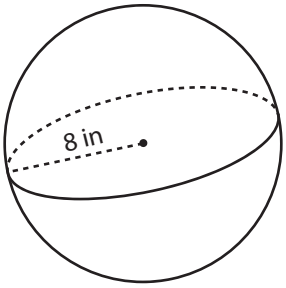

9)

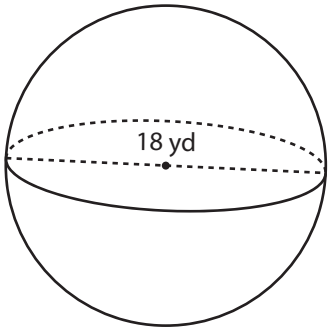