Perimeter of Mixed Shapes

Find the perimeter of each shape. (Use 3.14 for π.)

1)

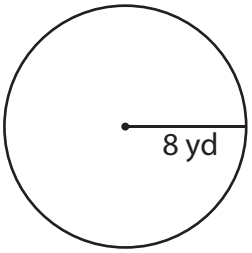

2)

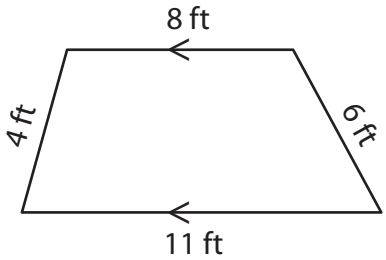

3)

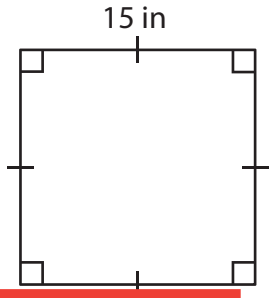

Per

4)

Per

Preview

Become a member to unlock unrestricted access to both printable and online worksheets.

www.tutoringhour.com

7)

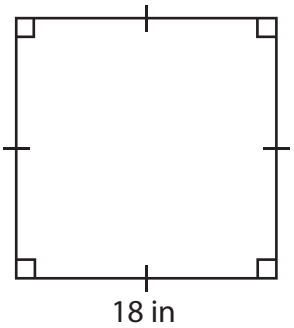

8)

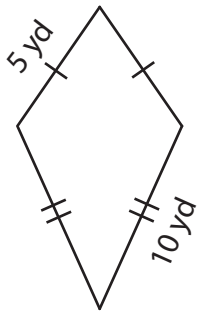

9)

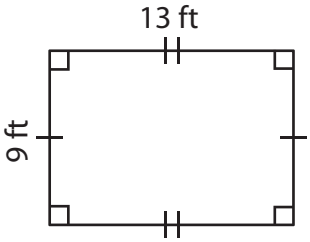

Perimeter = _____

Perimeter = _____

Perimeter = _____